Name_____

Date_____Pd____

UNIT II: Worksheet 5

x vs **t Graph**	**v** vs **t Graph**	**Written Description**	**Motion Map**
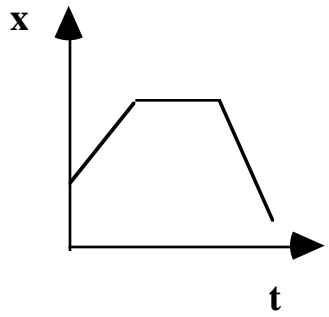			
	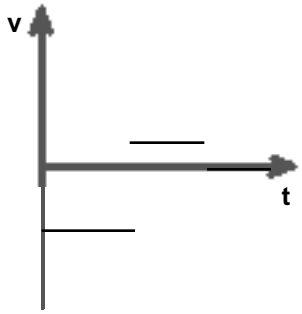		
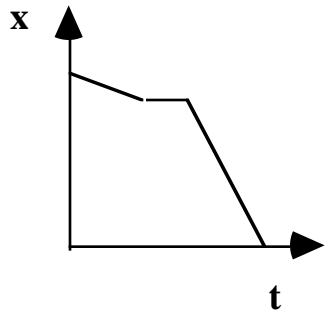			
	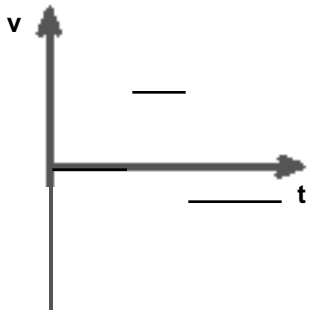		

		Object moves with constant positive velocity for 4 seconds. Then, it stops for 2 seconds and returns to the initial position in 2 seconds.	
			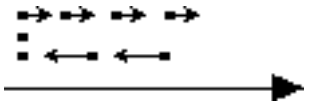
		Object A starts 10m to the right of the origin and moves to the left at 2 m/s. Object B starts at the origin and moves to the right at 3m/s.	
			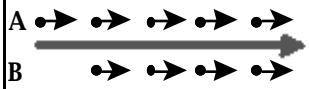